# Area under a graph

**A LEVEL LINKS**
**Scheme of work:** 7b. Definite integrals and areas under curves

## Key points

- To estimate the area under a curve, draw a chord between the two points you are finding the area between and straight lines down to the horizontal axis to create a trapezium. The area of the trapezium is an approximation for the area under a curve.

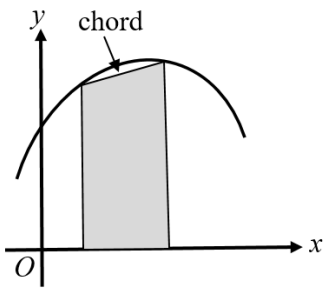


- The area of a trapezium = $\frac{1}{2}h(a+b)$

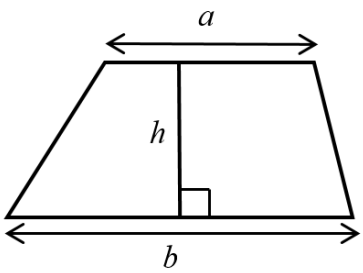


## Examples

**Example 1**

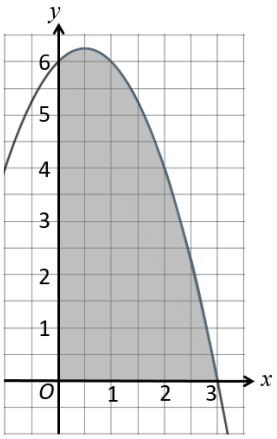

Estimate the area of the region between the curve $y = (3 - x)(2 + x)$ and the $x$-axis from $x = 0$ to $x = 3$. Use three strips of width 1 unit.

| $x$ | 0 | 1 | 2 | 3 |
|---|---|---|---|---|
| $y = (3 - x)(2 + x)$ | 6 | 6 | 4 | 0 |

Trapezium 1:
$a_1 = 6 - 0 = 6,\ b_1 = 6 - 0 = 6$
Trapezium 2:
$a_2 = 6 - 0 = 6,\ b_2 = 4 - 0 = 4$
Trapezium 3:
$a_3 = 4 - 0 = 4,\ a_3 = 0 - 0 = 0$

**1** Use a table to record the value of $y$ on the curve for each value of $x$.

**2** Work out the dimensions of each trapezium. The distances between the $y$-values on the curve and the $x$-axis give the values for $a$.

*(continued on next page)*

| | |
|---|---|
| $\frac{1}{2}h(a_1+b_1)=\frac{1}{2}\times 1(6+6)=6$<br>$\frac{1}{2}h(a_2+b_2)=\frac{1}{2}\times 1(6+4)=5$<br>$\frac{1}{2}h(a_3+b_3)=\frac{1}{2}\times 1(4+0)=2$<br><br>Area = 6 + 5 + 2 = 13 units$^2$ | **3** Work out the area of each trapezium. $h = 1$ since the width of each trapezium is 1 unit.<br><br>**4** Work out the total area. Remember to give units with your answer. |

**Example 2**

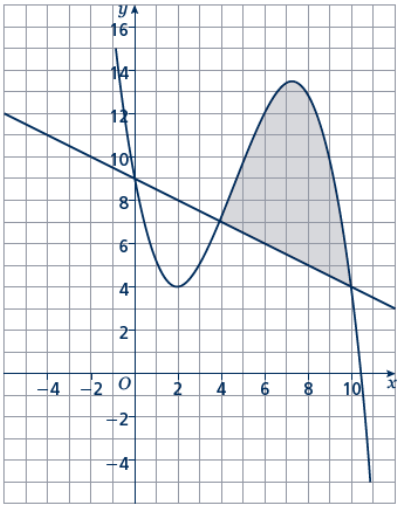

Estimate the shaded area.
Use three strips of width 2 units.

| | |
|---|---|
| | **1** Use a table to record $y$ on the curve for each value of $x$. |
| | **2** Use a table to record $y$ on the straight line for each value of $x$. |
| Trapezium 1:<br>$a_1 = 7-7=0$, $b_1 = 12-6=6$<br>Trapezium 2:<br>$a_2 = 12-6=6$, $b_2 = 13-5=8$<br>Trapezium 3:<br>$a_3 = 13-5=8$, $a_3 = 4-4=0$ | **3** Work out the dimensions of each trapezium. The distances between the $y$-values on the curve and the $y$-values on the straight line give the values for $a$. |
| $\frac{1}{2}h(a_1+b_1)=\frac{1}{2}\times 2(0+6)=6$<br>$\frac{1}{2}h(a_2+b_2)=\frac{1}{2}\times 2(6+8)=14$<br>$\frac{1}{2}h(a_3+b_3)=\frac{1}{2}\times 2(8+0)=8$ | **4** Work out the area of each trapezium. $h = 2$ since the width of each trapezium is 2 units. |
| Area = 6 + 14 + 8 = 28 units$^2$ | **5** Work out the total area. Remember to give units with your answer. |

| $x$ | 4 | 6 | 8 | 10 |
|---|---|---|---|---|
| $y$ | 7 | 12 | 13 | 4 |

| $x$ | 4 | 6 | 8 | 10 |
|---|---|---|---|---|
| $y$ | 7 | 6 | 5 | 4 |

## Practice

**Hint:**

For a full answer, remember to include 'units$^2$'.

**1** Estimate the area of the region between the curve $y = (5 - x)(x + 2)$ and the $x$-axis from $x = 1$ to $x = 5$.
Use four strips of width 1 unit.

**2**

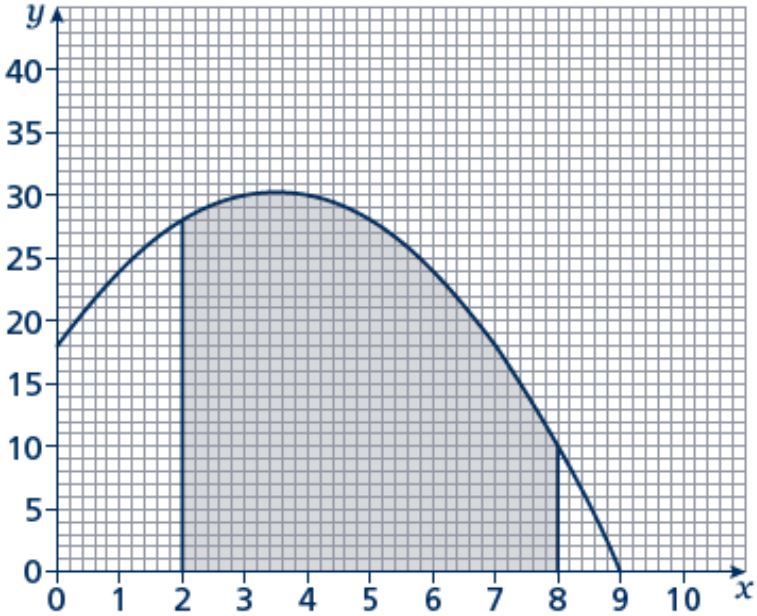

Estimate the shaded area shown on the axes.
Use six strips of width 1 unit.

**3** Estimate the area of the region between the curve $y = x^2 - 8x + 18$ and the $x$-axis from $x = 2$ to $x = 6$.
Use four strips of width 1 unit.

**4**

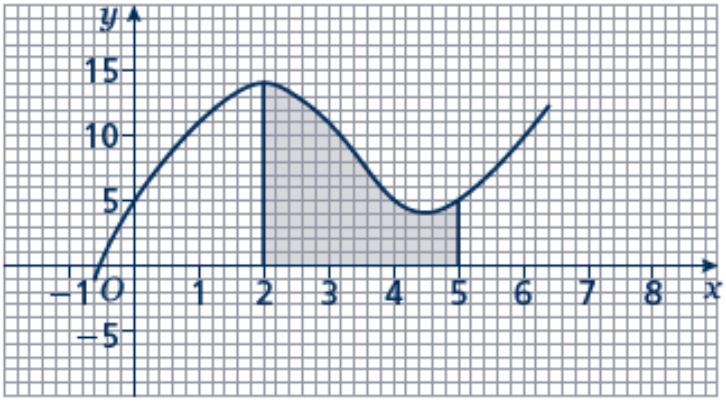

Estimate the shaded area.
Use six strips of width $\frac{1}{2}$ unit.

**5** Estimate the area of the region between the curve $y = -x^2 - 4x + 5$ and the $x$-axis from $x = -5$ to $x = 1$.
Use six strips of width 1 unit.

**6**

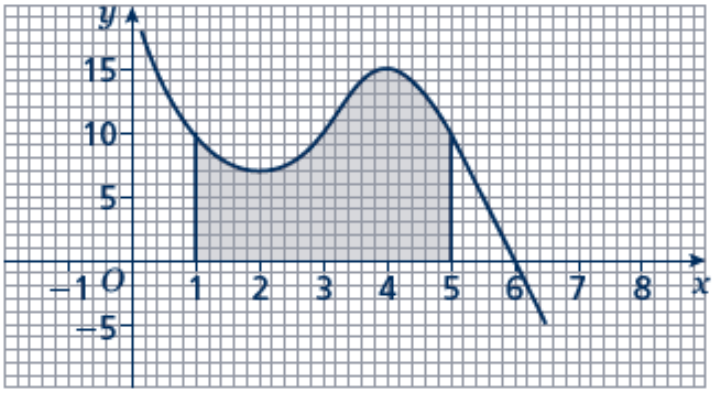

Estimate the shaded area.
Use four strips of equal width.

**7** Estimate the area of the region between the curve $y = -x^2 + 2x + 15$ and the $x$-axis from $x = 2$ to $x = 5$.
Use six strips of equal width.

**8**

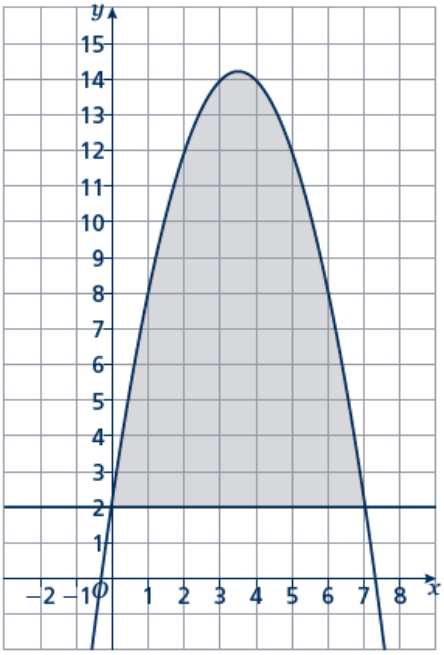

Estimate the shaded area.
Use seven strips of equal width.

## Extend

**9**

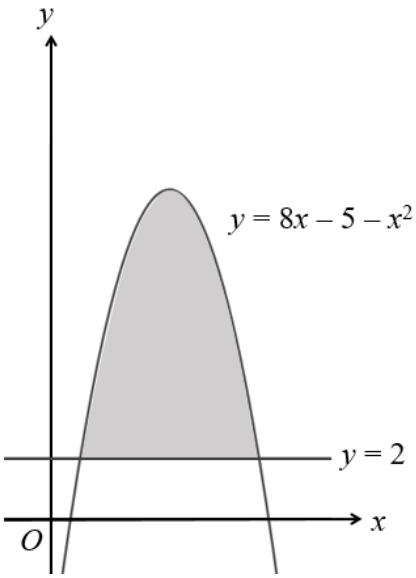

The curve $y = 8x - 5 - x^2$ and the line $y = 2$ are shown in the sketch.
Estimate the shaded area using six strips of equal width.

**10**

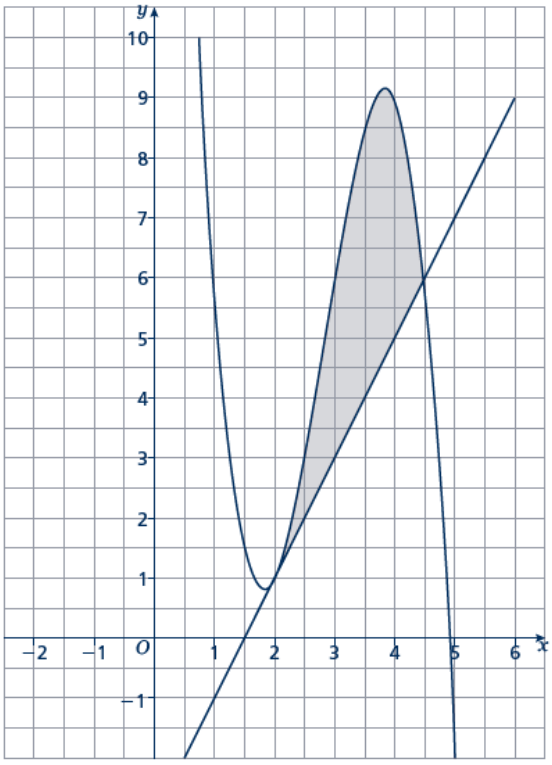

Estimate the shaded area using five strips of equal width.

## Answers

**1** 34 units$^2$

**2** 149 units$^2$

**3** 14 units$^2$

**4** $25\frac{1}{4}$ units$^2$

**5** 35 units$^2$

**6** 42 units$^2$

**7** $26\frac{7}{8}$ units$^2$

**8** 56 units$^2$

**9** 35 units$^2$

**10** $6\frac{1}{4}$ units$^2$